Moon watch worksheet

Look for the Moon during the day and night. Write down the time that you see it. What part of the sky was the Moon in when you saw it? Is the location **up high** in the sky or **low down**?

Colour the picture of the Moon so it looks like the view you see.

MONDAY

Time:

Location:

TUESDAY

Time:

Location:

WEDNESDAY

Time:

Location:

THURSDAY

Time:

Location:

FRIDAY

Time:

Location:

SATURDAY

Time:

Location:

SUNDAY

Time:

Location:

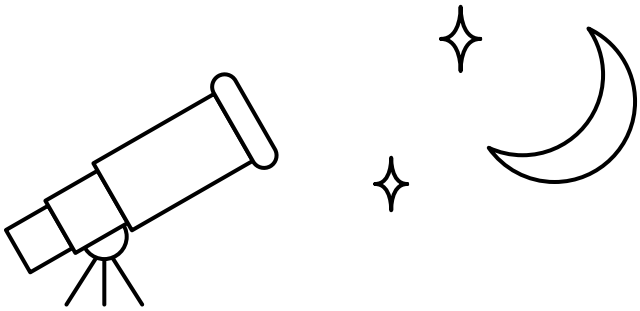

MUSEUM
MEMBERS